8以內的數量分解

將房子分成兩堆後，分別給小豬和大野狼，再畫○做記錄。

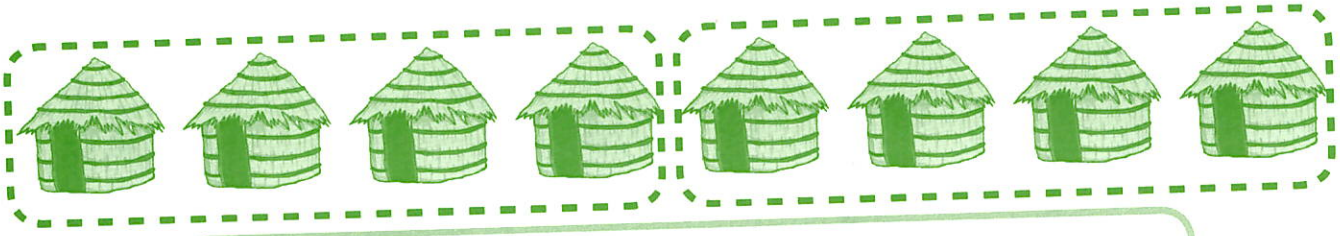

○○○○○○○○

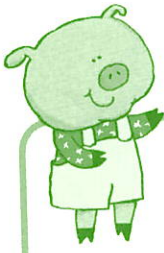

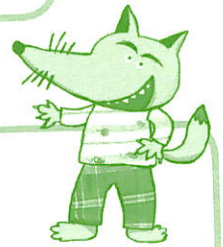

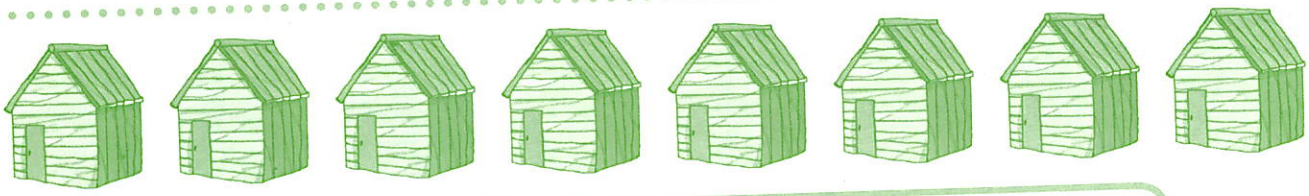

○○○○○○○○

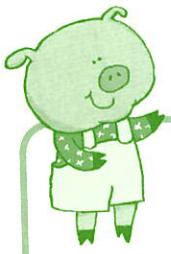

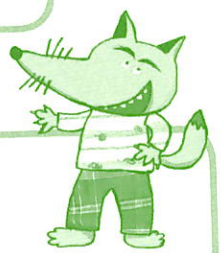

請依題意，將蔬菜分成兩堆，並圈起來。

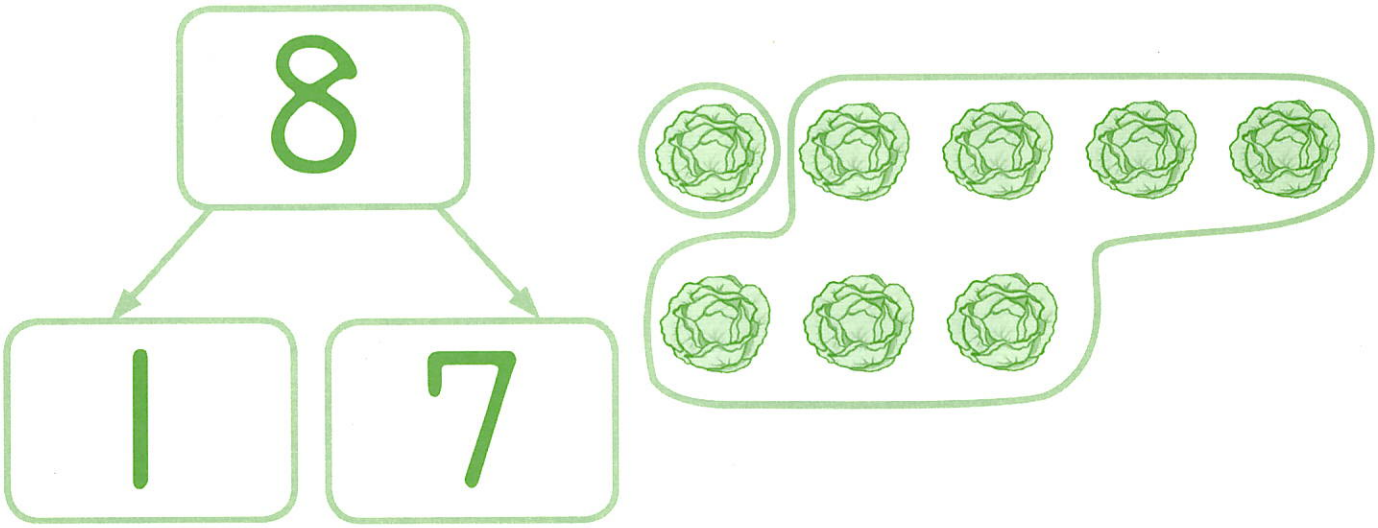

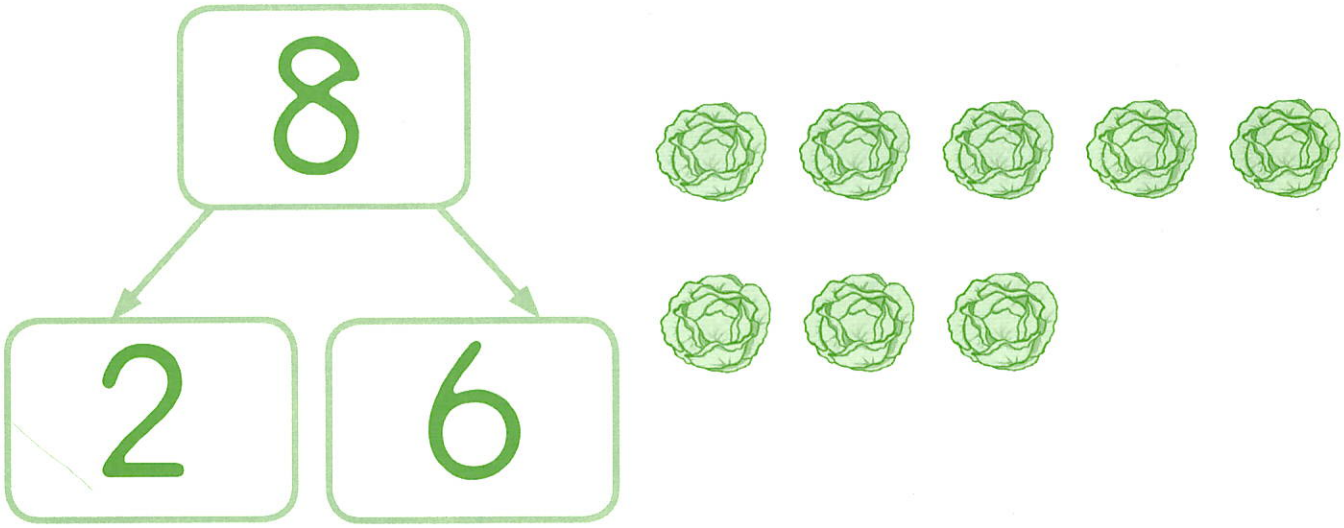

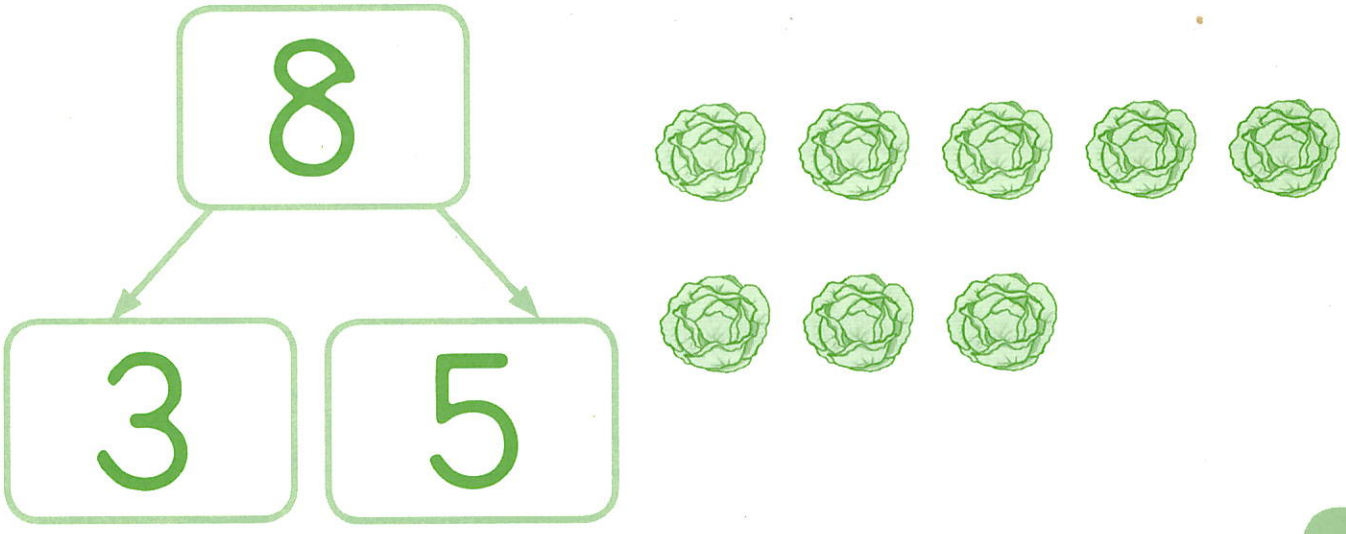

複習8～9的分解與合成

農夫的扁擔兩邊都要有8顆鳳梨，不夠的請畫○補上。

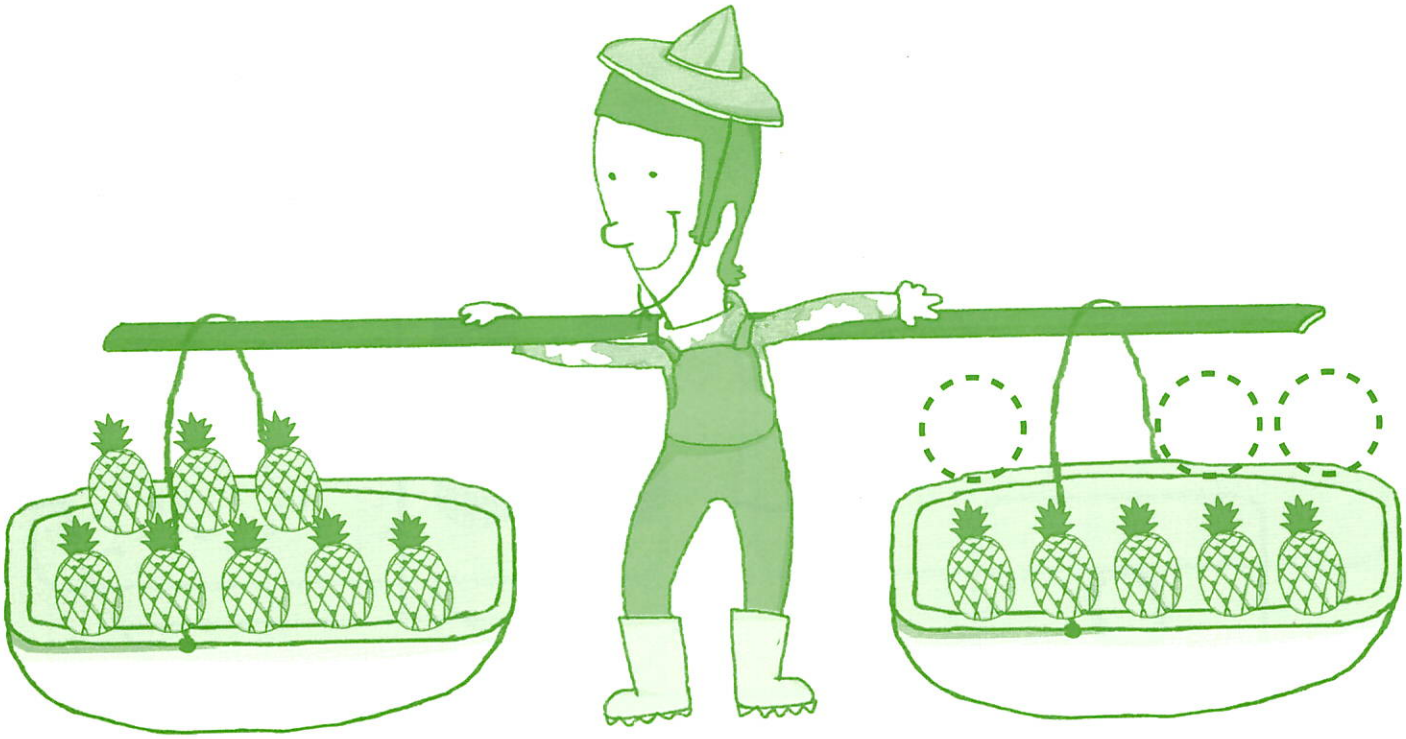

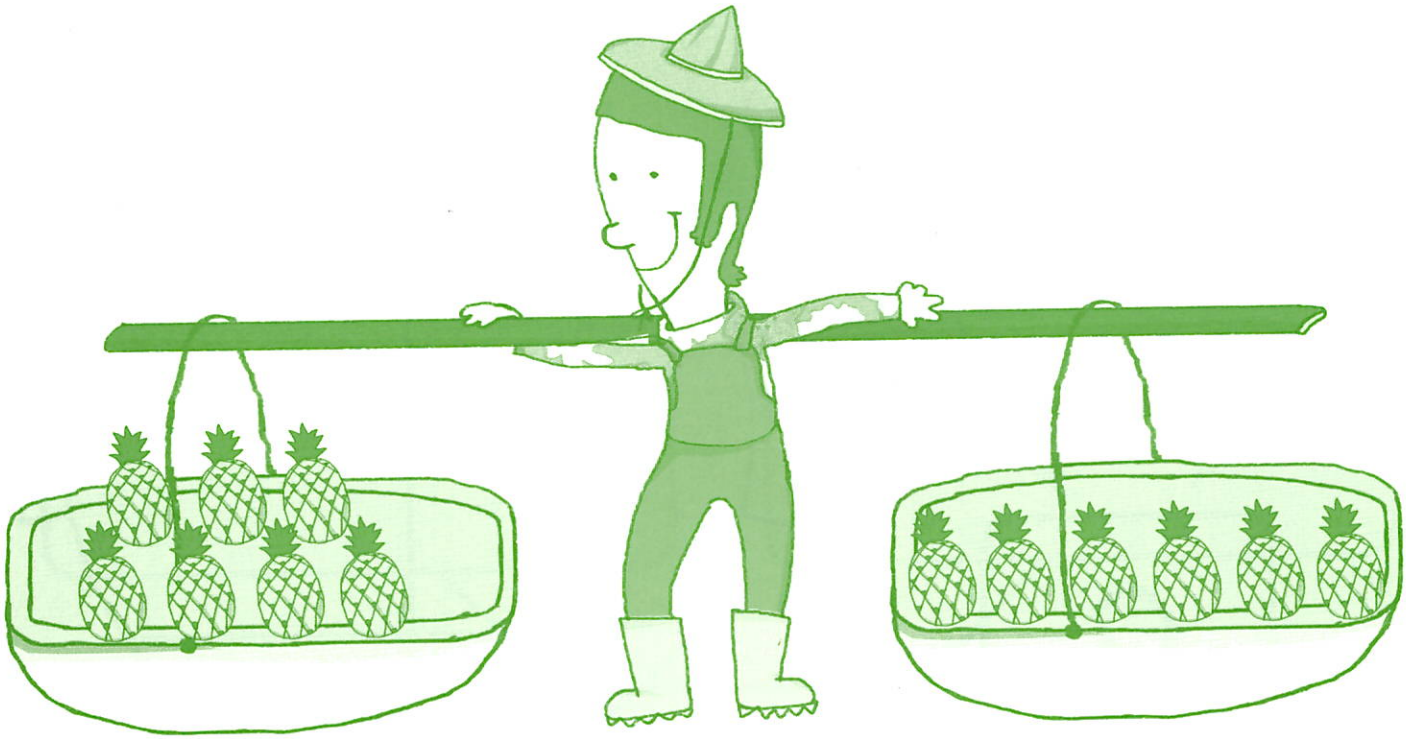

大力士右邊和左邊的籃子裡都要有9個啞鈴，不夠的請畫○補上。

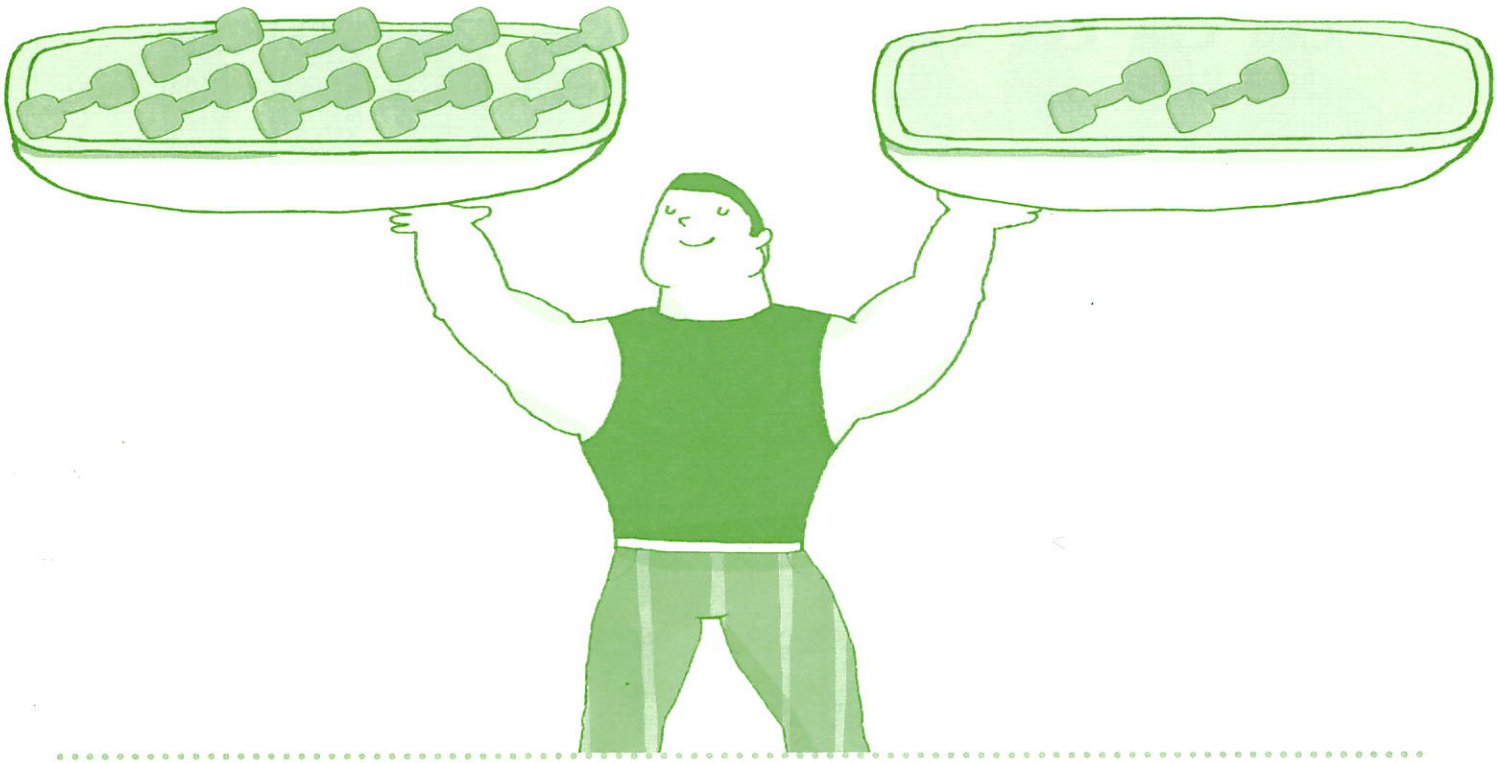

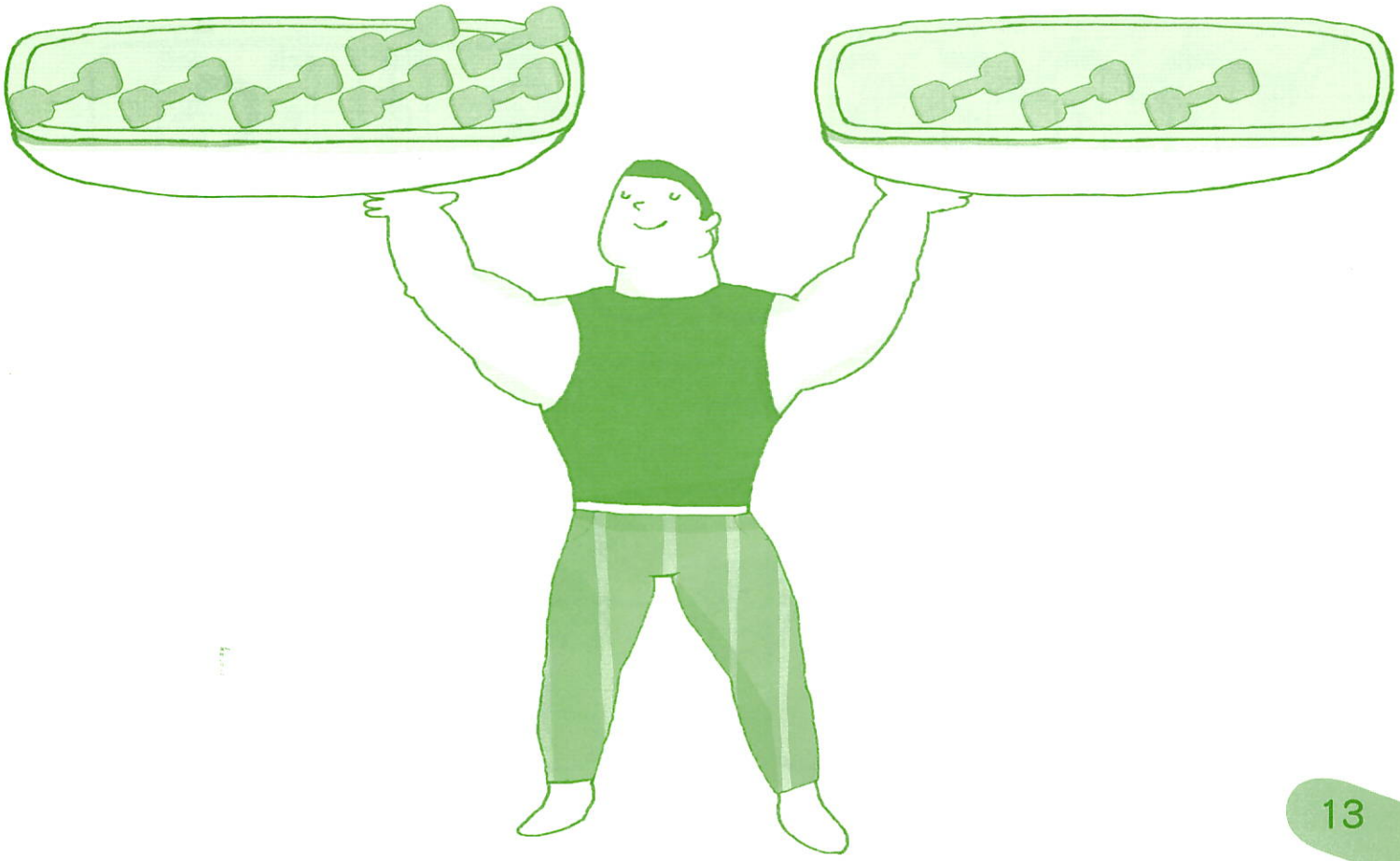

10以內的數量分解

將物品分成兩堆後，分別給袋鼠和無尾熊，再將結果畫○做記錄。

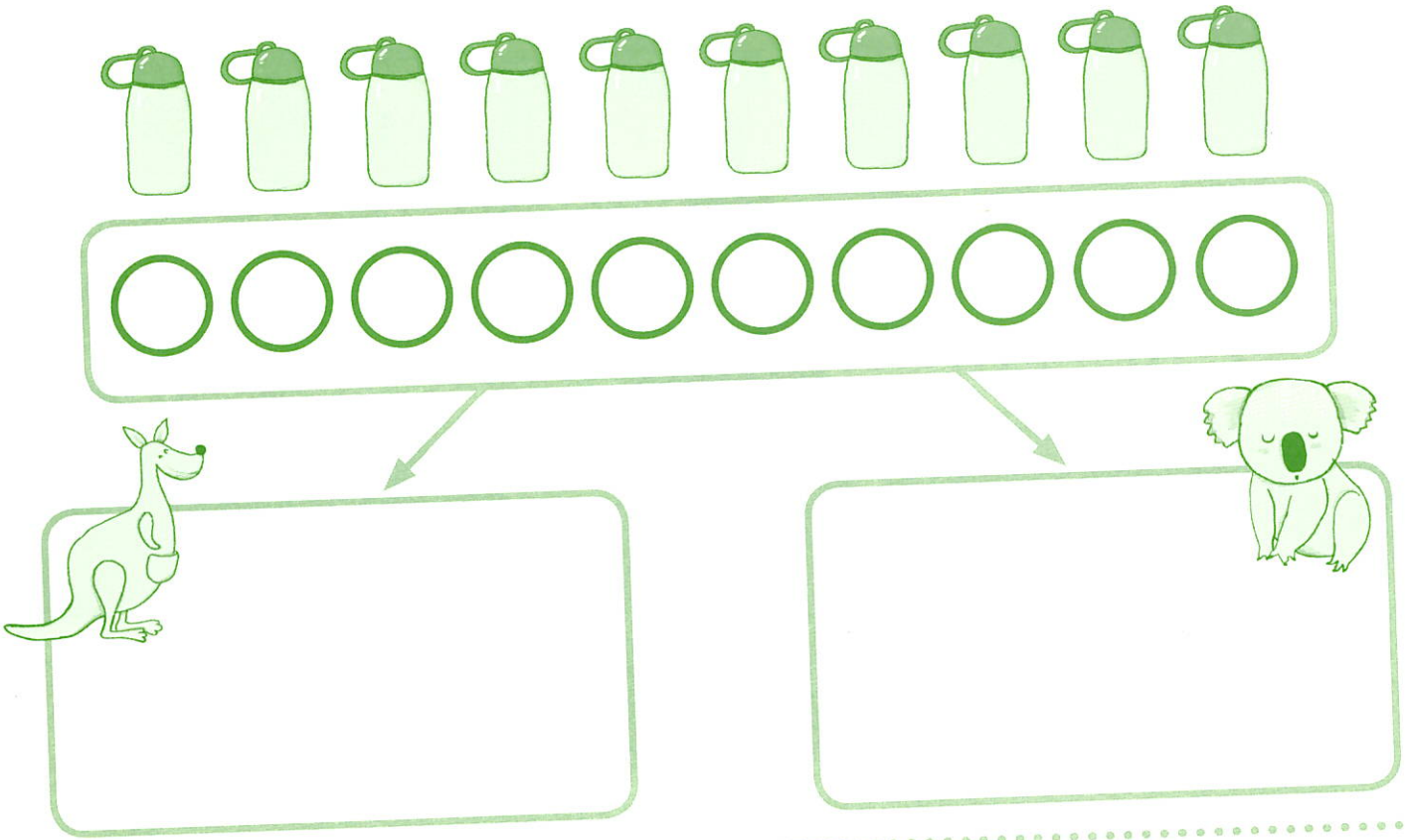

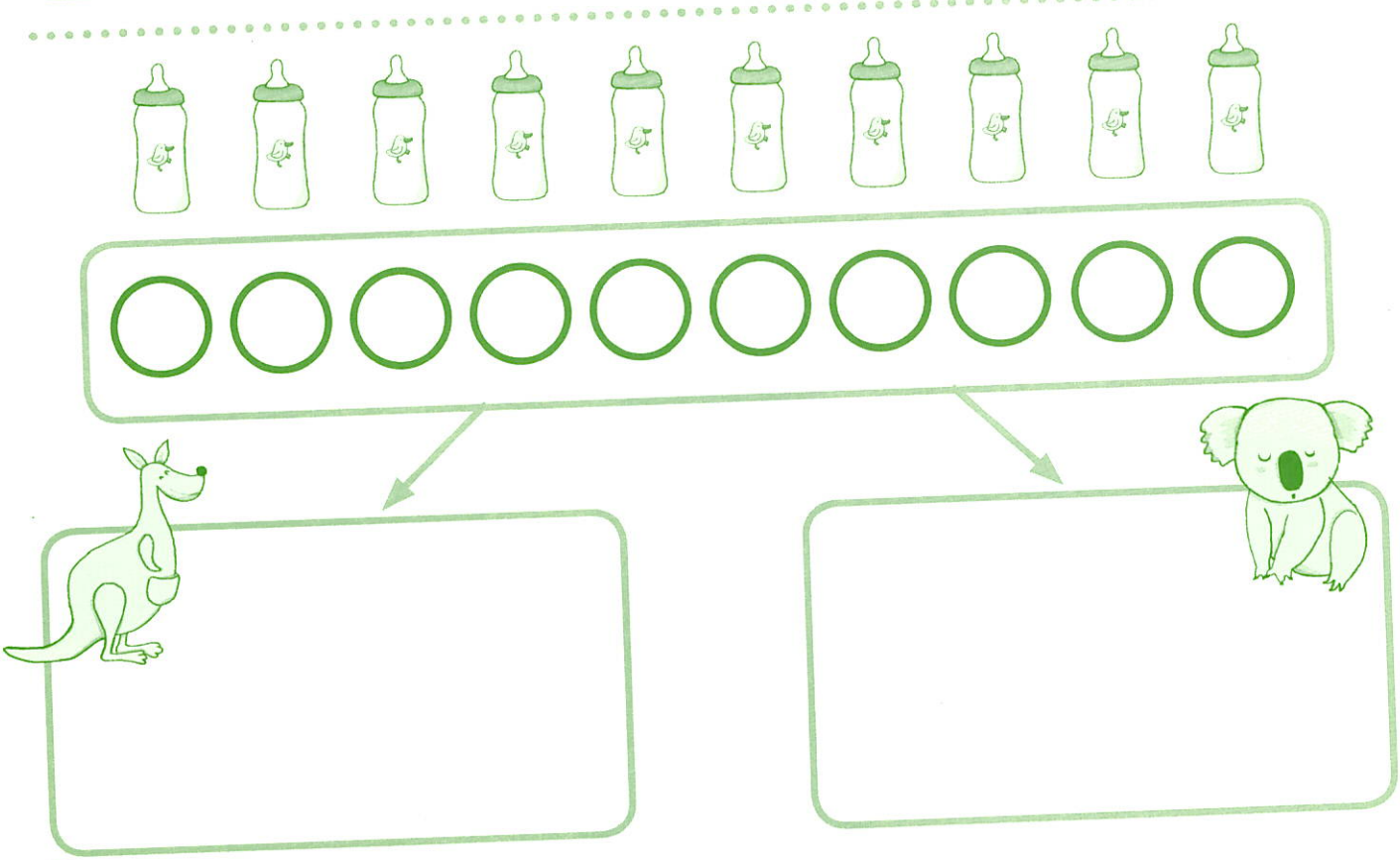

請依題意，將小動物分成兩堆，並圈起來。

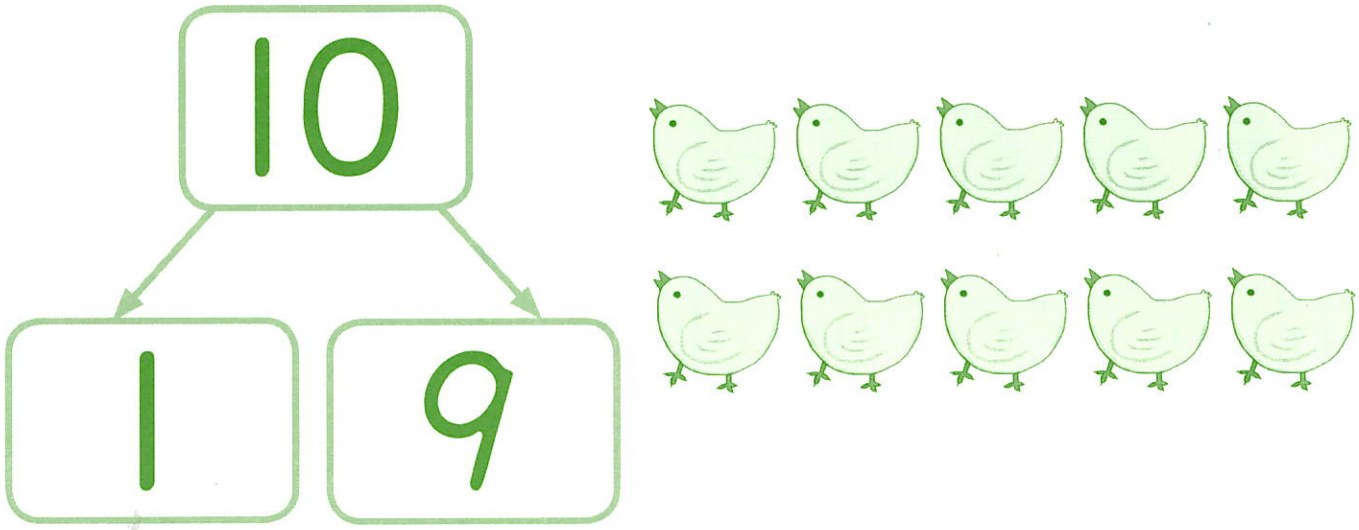

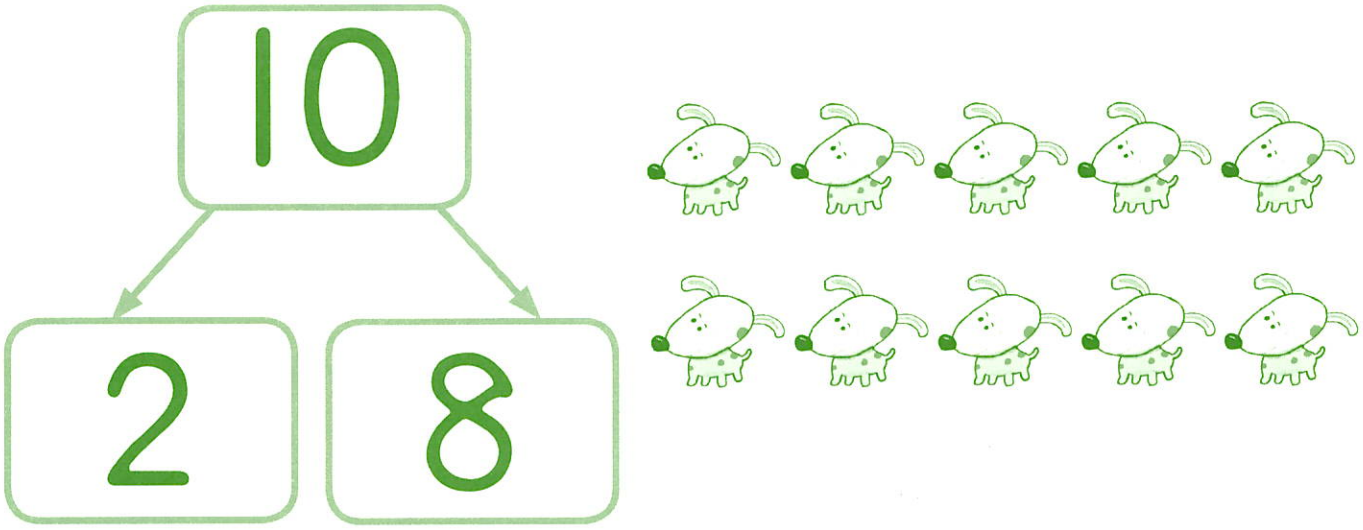

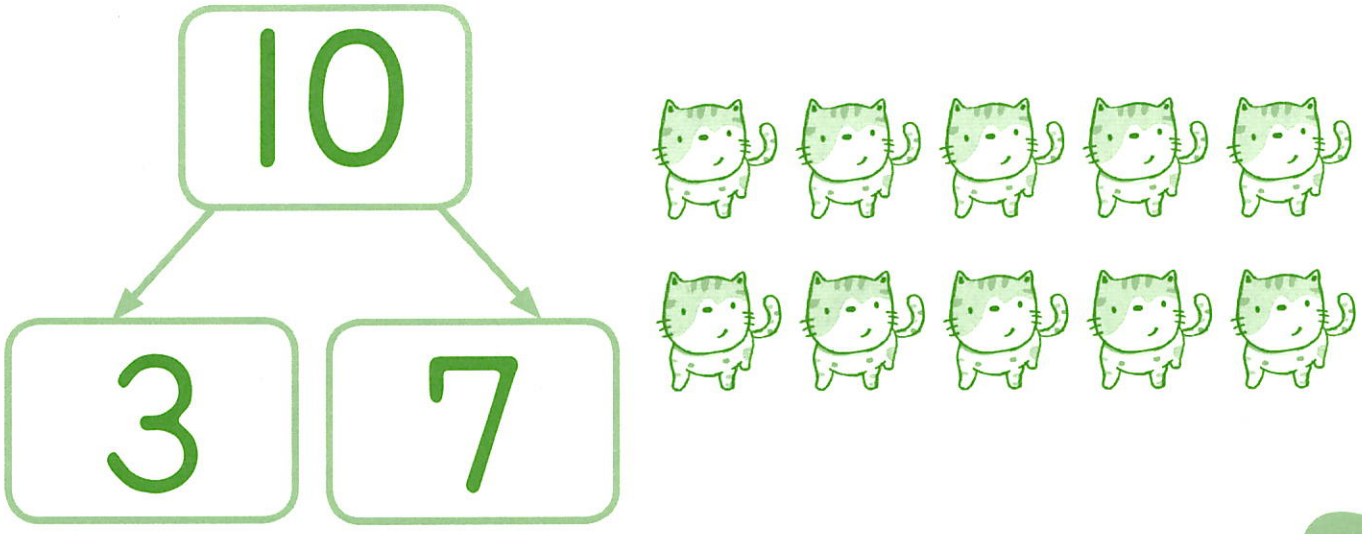

每種食物合起來是多少呢？請依題意畫○，再寫下正確的答案。

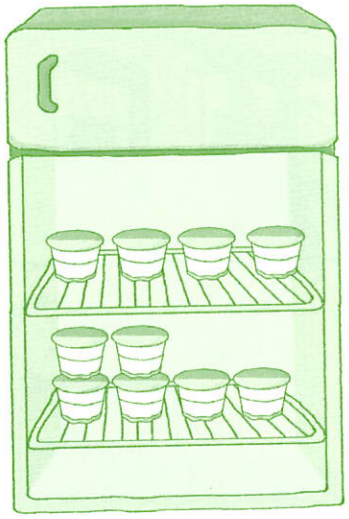

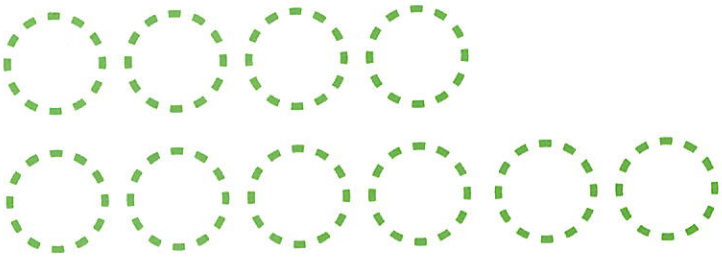

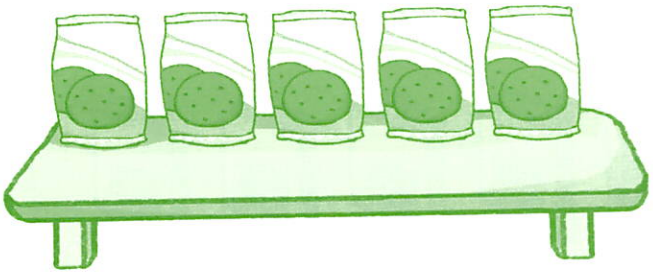

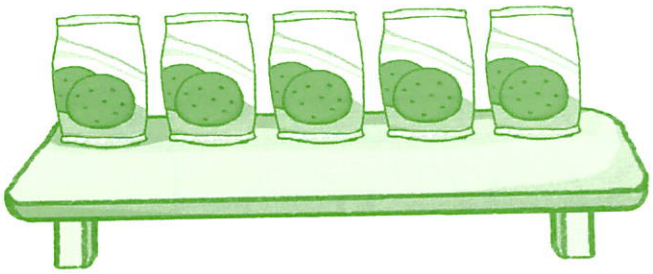

上層有 ☐ 個布丁，下層有 ☐ 個布丁，

共有 ☐ 個布丁。

上層有 ☐ 包餅乾，下層有 ☐ 包餅乾，

共有 ☐ 包餅乾。

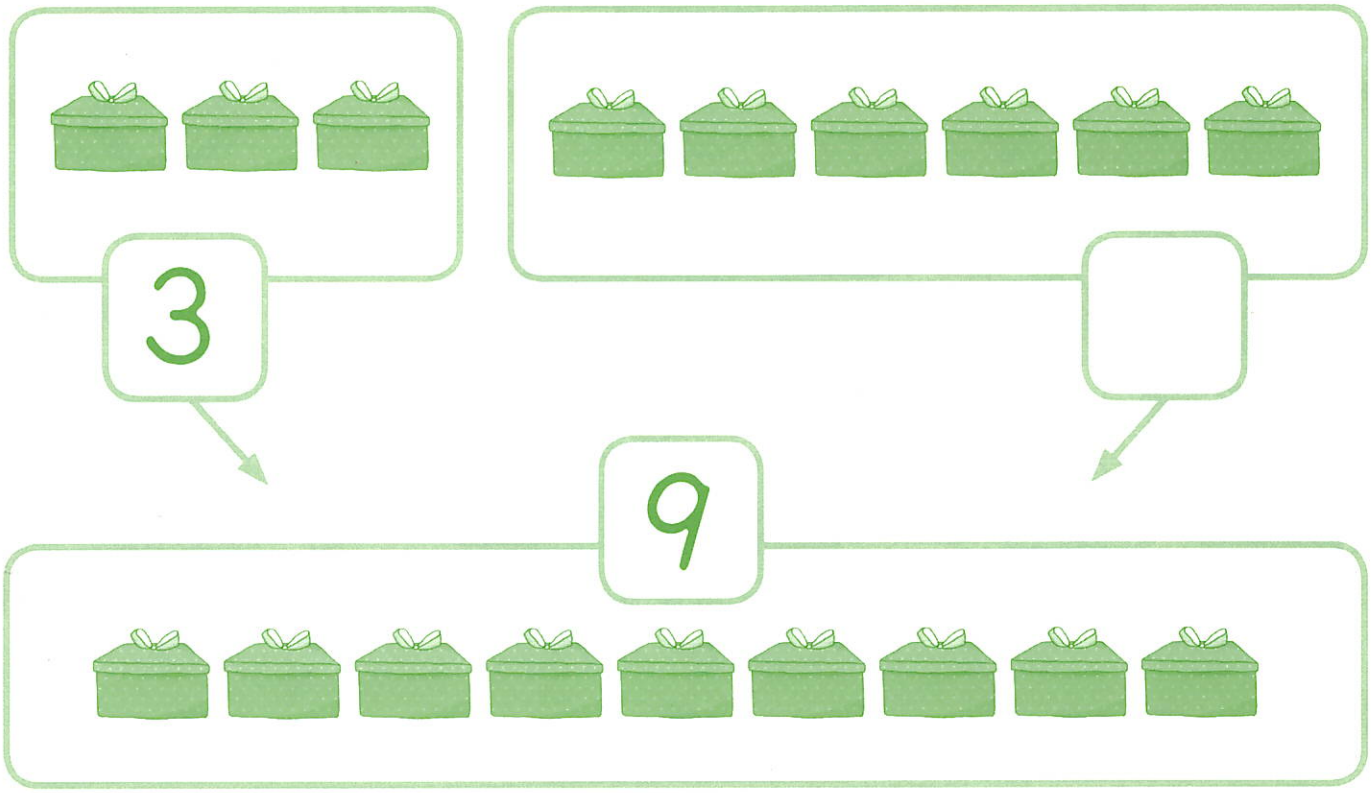

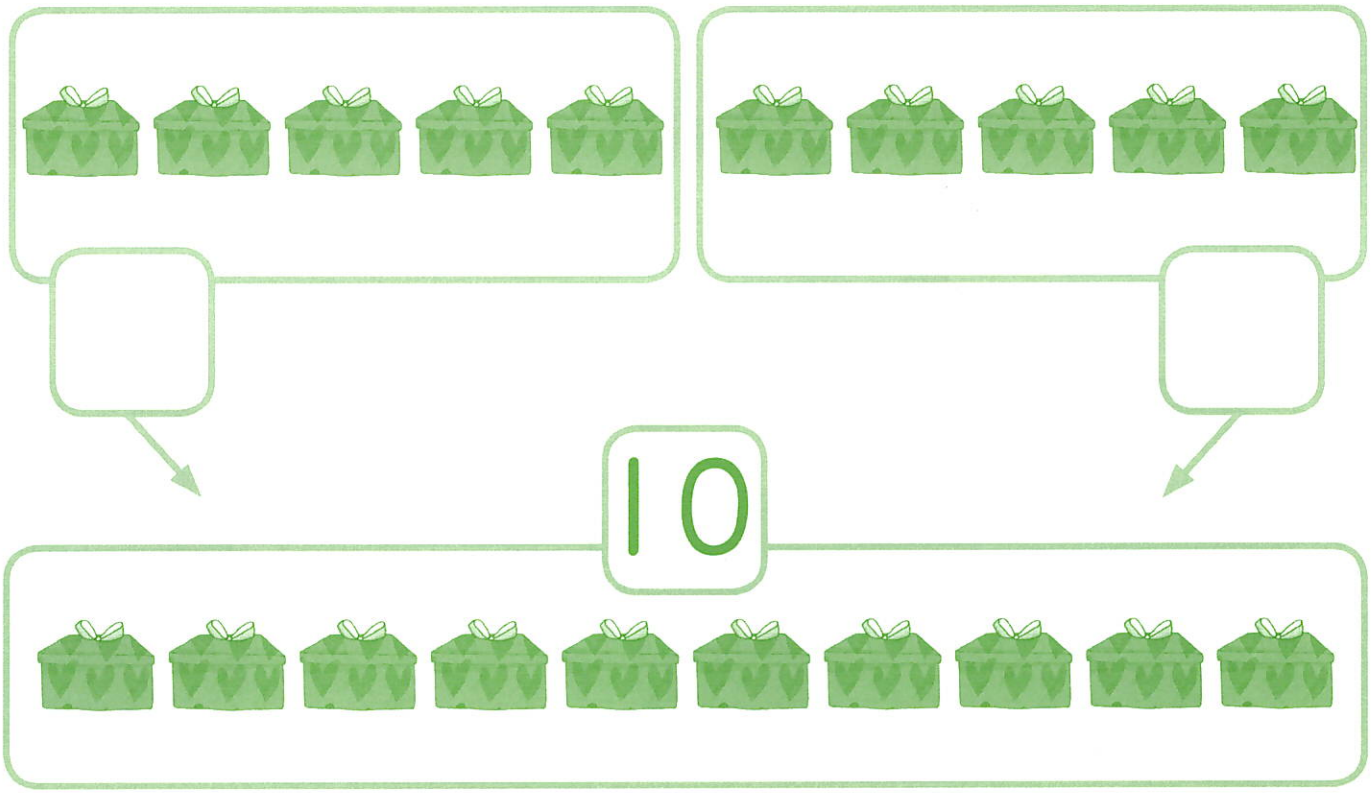

這些禮物盒放在一起後，共有多少呢？請依題意，在□中寫下正確的數字。