set 1

This set contains greater than, less than, or equal to practice with numbers 0-10.

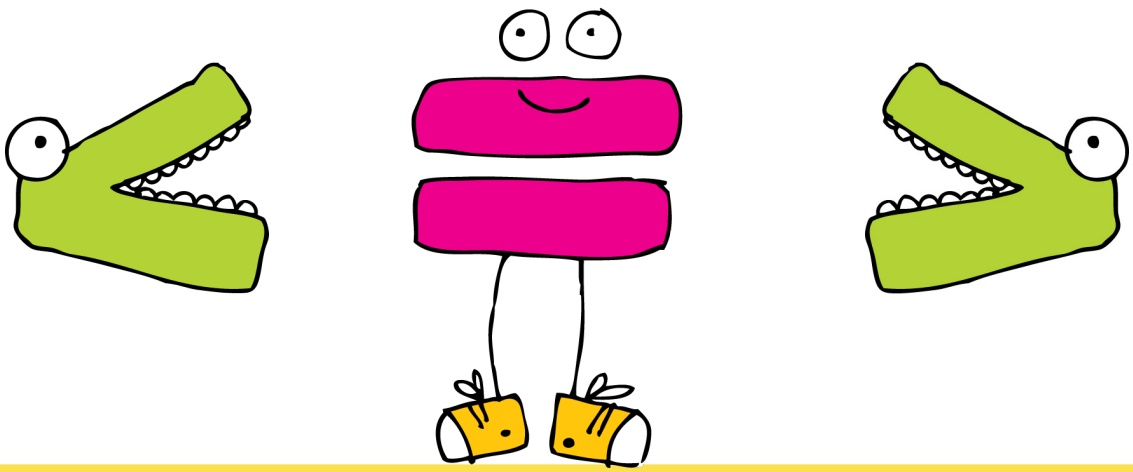

5	□	5
9	□	7

5	□	3
8	□	10

4		2
1		6

3		4
6		6

2	□	0
9	□	9

3		1
2		6

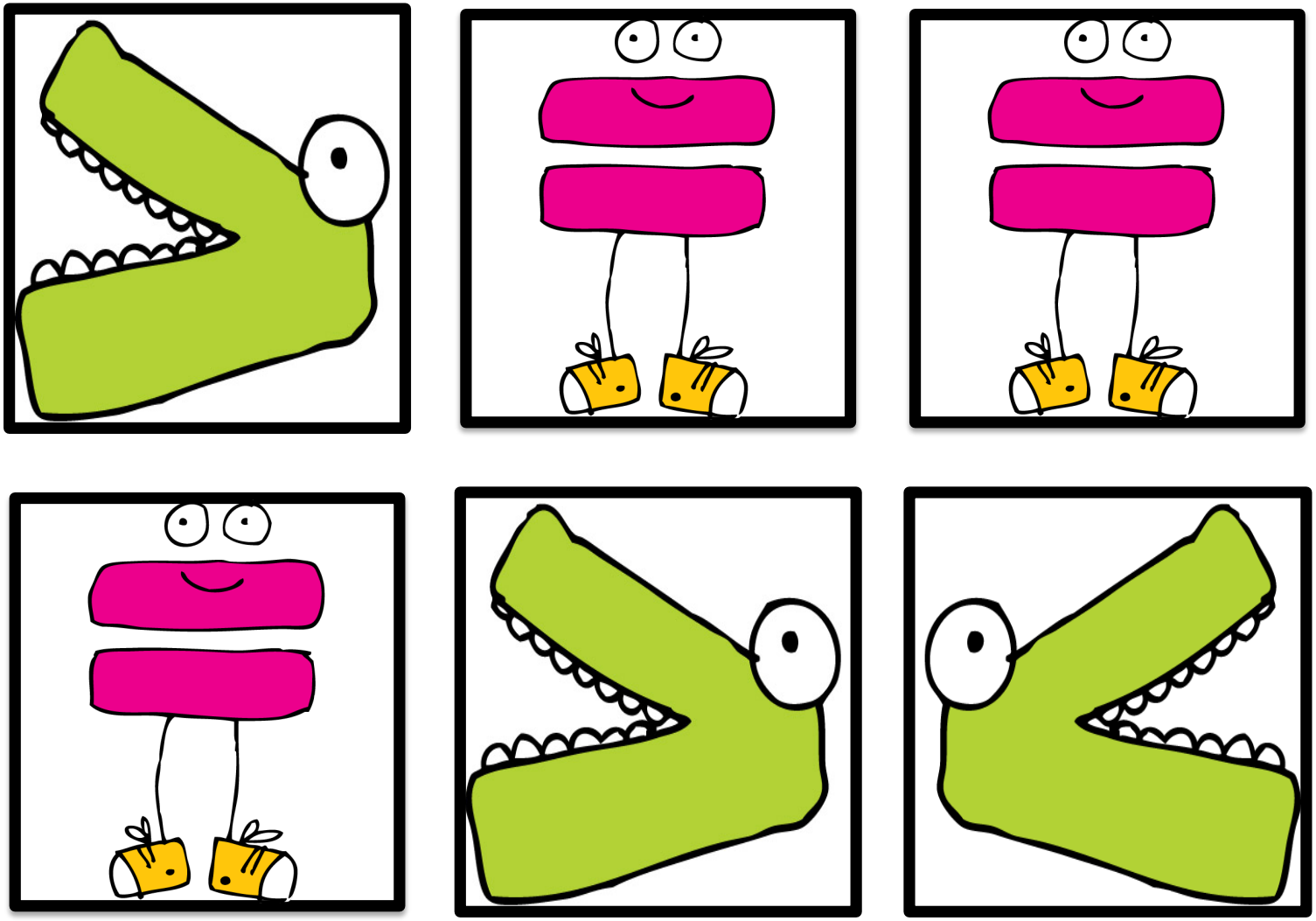

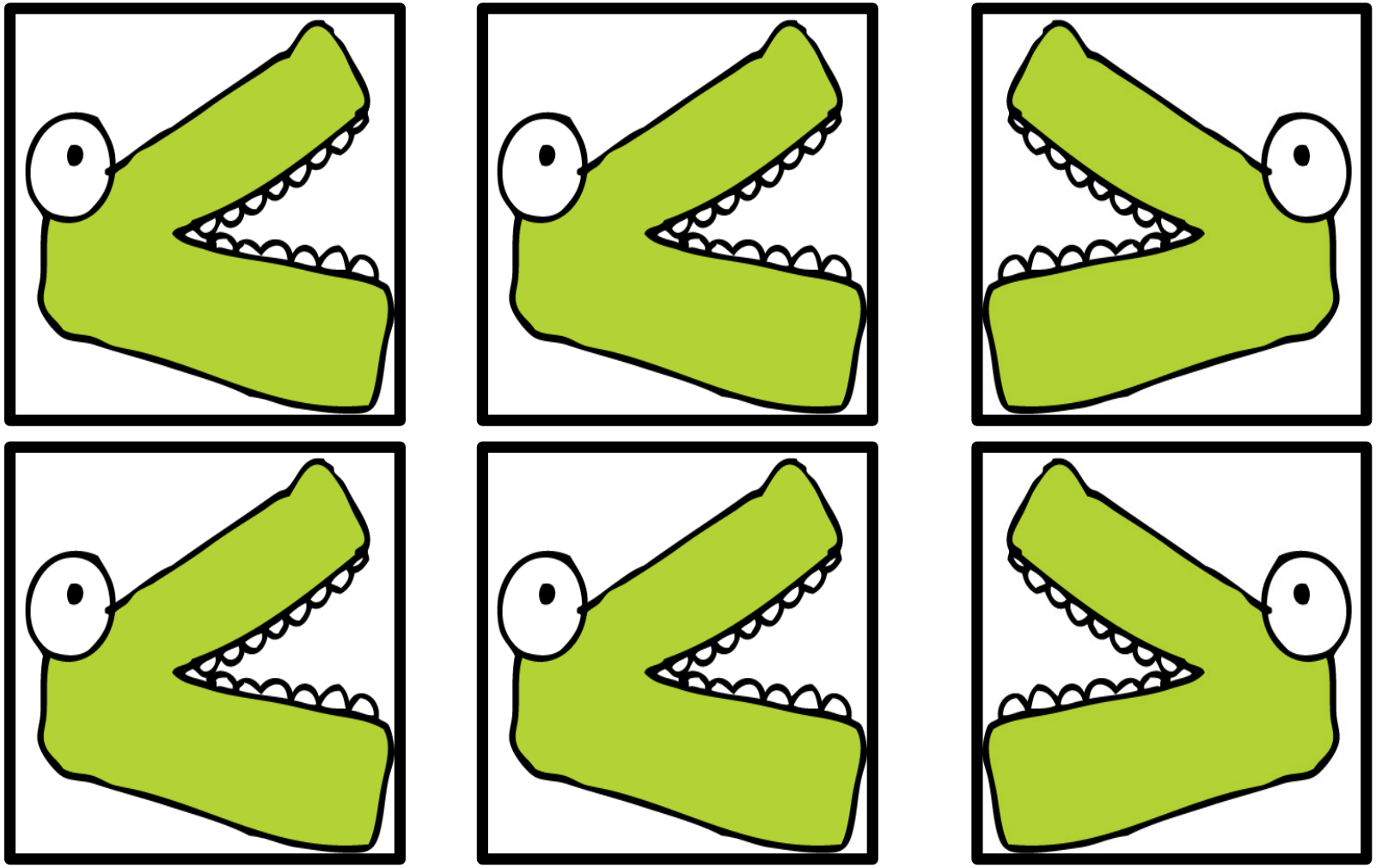

set 2

This set contains greater than, less than, or equal to practice with numbers 11-20.

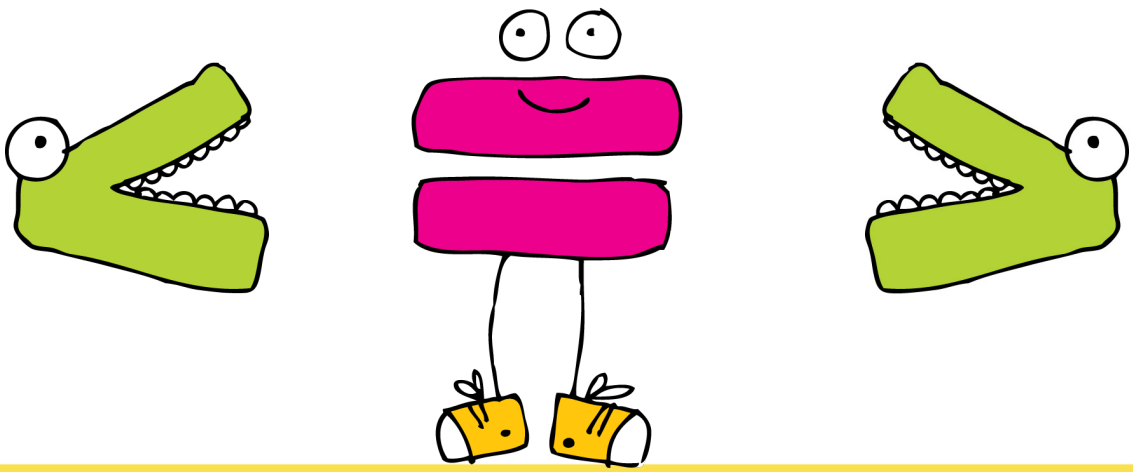

12		12
20		16

18		18
13		11

11		12
15		16

13		12
17		19

15		12
14		16

11		14
20		17

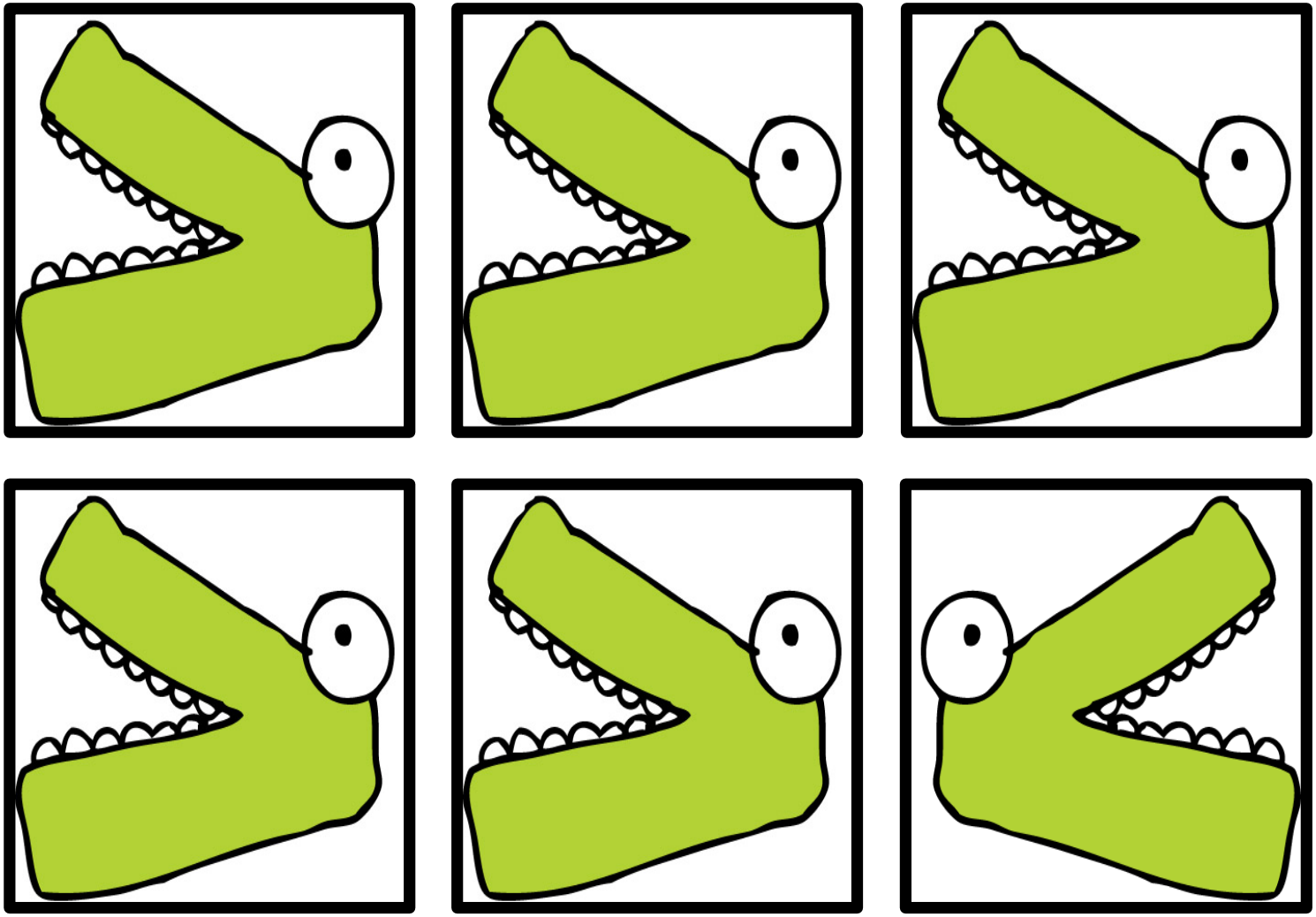

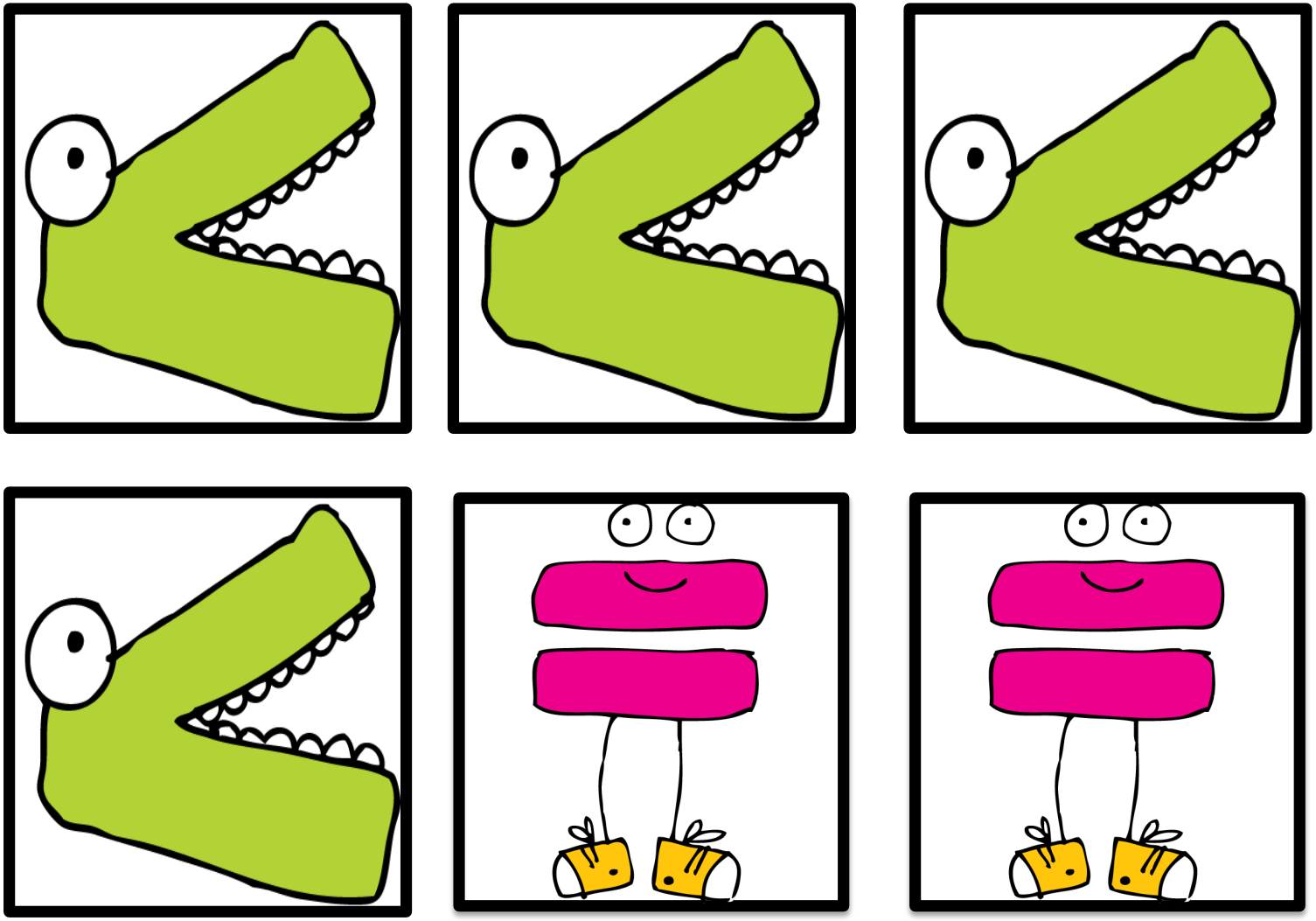

clipart by kpndoodles

visit my blog! www.littlestscholars.blogspot.com